Name: _____ Date: _____

CELL DIVISION - PHASES OF MITOSIS

For each phase of mitosis (Prophase, Metaphase, Anaphase, Telophase), write the key changes that occur in that stage.

NAME OF STEP	DESCRIPTION OF STEP	ILLUSTRATION OF STEP
INTERPHASE		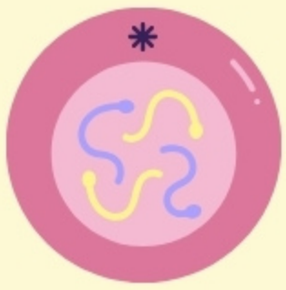
PROPHASE		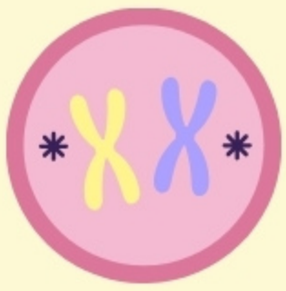
METAPHASE		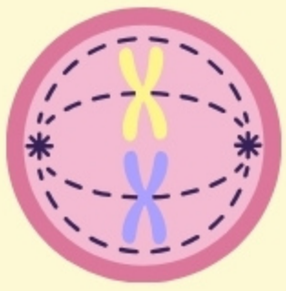
ANAPHASE		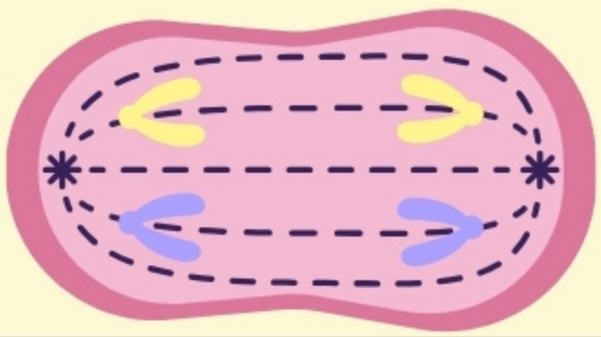
TELOPHASE		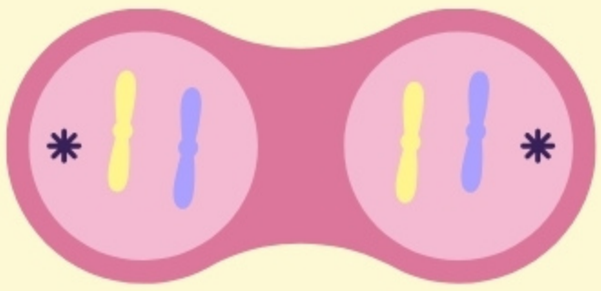
CYTOKINESIS		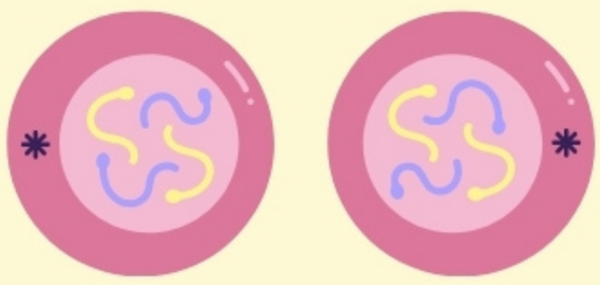

SCIENCE A PLUS
scienceaplusedu.com